Name _____

Using Models

HANDS-ON LESSON

Let's Learn!

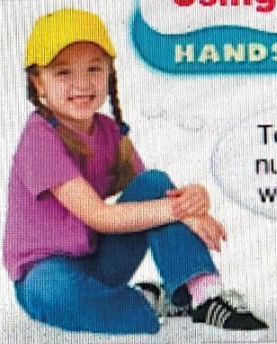

Listen Listen to the addition story. How many home runs did the team hit in both seasons?

$26 + 43 = ?$

To add 2-digit numbers, start with the ones.

Model the addends.

tens	ones

Add the ones.

tens	ones
2	6
+ 4	3
	9

Then add the tens.

tens	ones
2	6
+ 4	3
6	9

The team hit 69 home runs in both seasons.

Add. Use ▬ and ■.

1.

tens	ones
2	1
+ 1	7
3	8

tens	ones

2.

tens	ones
3	4
+ 2	3

tens	ones

3.

tens	ones
4	1
+ 2	3

tens	ones

4.

tens	ones
3	6
+ 3	0

tens	ones

Talk It Over

5. Tell how you use models to add ones and tens.

Copyright © by William H. Sadlier, Inc. All rights reserved.